Drawing a Triangle

Name:_____

Grade Math

Using the following information, draw a triangle.

1. A triangle has sides 19, an angle 50° and an angle of 60°.

Triangle

2. A triangle has two sides lengths of 7 cm, 7 cm, and an angle of 60°.

Triangle

3. A triangle has side of 5, angle of 85°, and an angle of 40°

Triangle

4. A triangle has two sides lengths of
   3 cm, 4 cm, and an angle of 90°.

Triangle