NAME_____

More Circle Practice

Directions: Find the area for each of the circles below...

The formula for the area of a circle is...	The formula for the circumference of a circle is...

1.

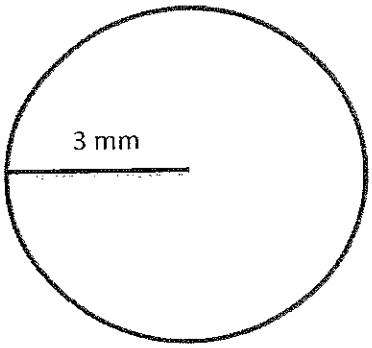

2.

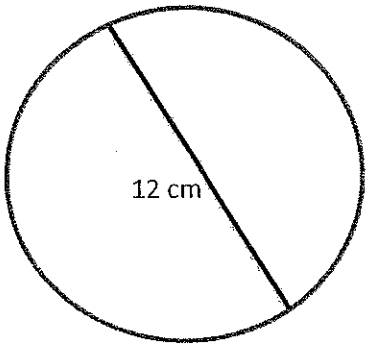

3.

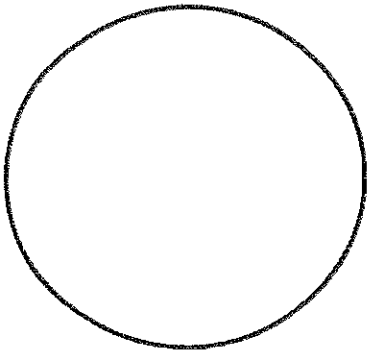

Circumference = 12 cm

4.

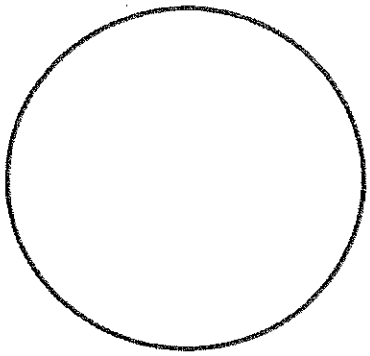

Circumference = 22 ft

5.

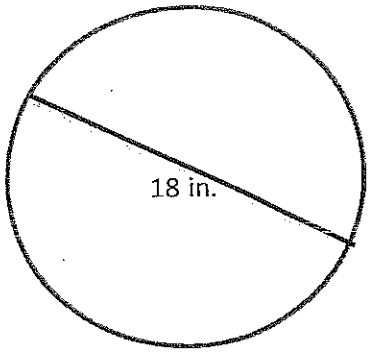

6.

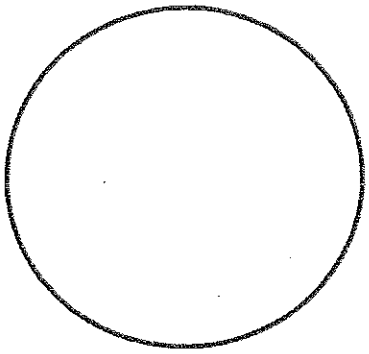

Circumference = 32 m

7.

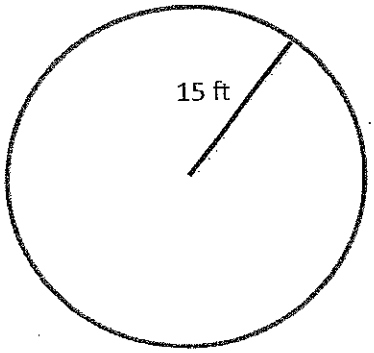

8.

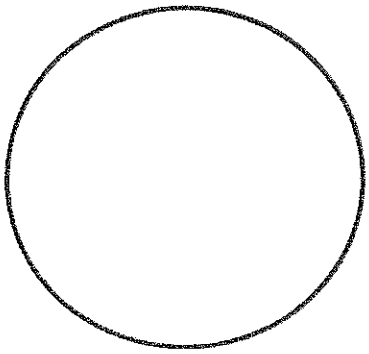

Circumference = 100 mm

9.

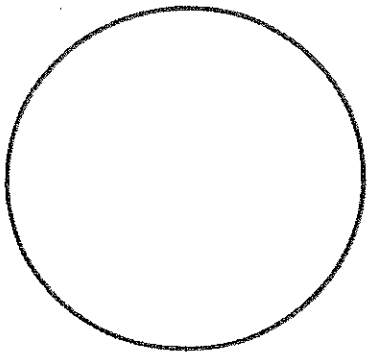

Circumference = 22 m

10.

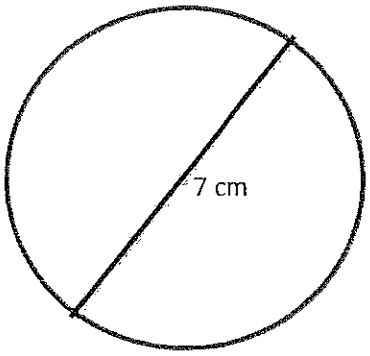